Simple Addition

Let's count and add the shapes together! Write the number of shapes in the empty box on the right.

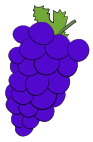	+	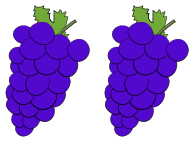	=	
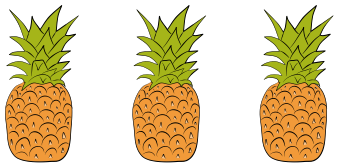	+	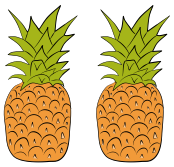	=	
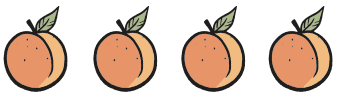	+	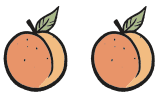	=	
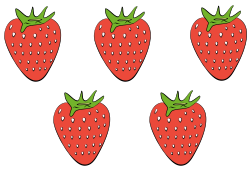	+	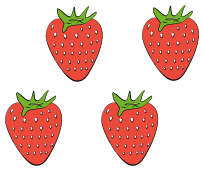	=	
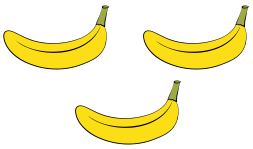	+	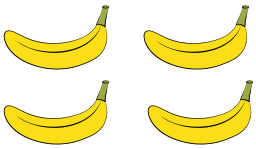	=	
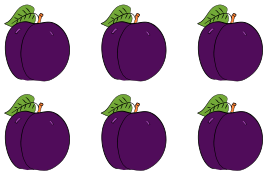	+	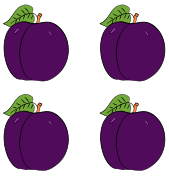	=	
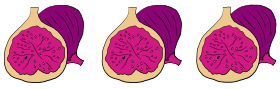	+	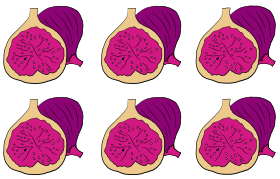	=	